Name_____ Date_____

Any Way You Slice It: Homework

Directions: For problem 1, circle all of the possible shapes that can be made by intersecting a rectangular prism.
For problems 2-8, name the cross section formed when the plane indicated slices the shape.

1. square
   equilateral triangle
   rectangle (not a square)
   triangle (not equilateral)
   pentagon
   hexagon
   octagon
   parallelogram (not a rectangle)
   circle

2

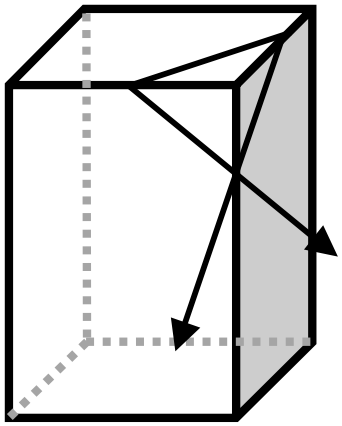

3.

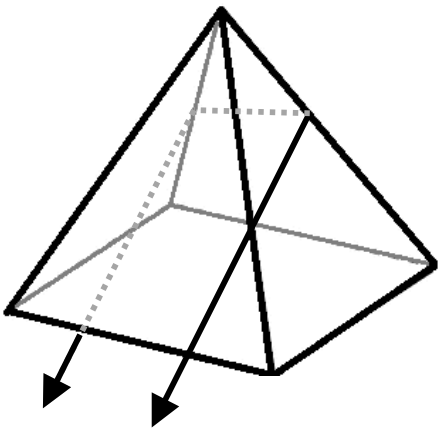

4.

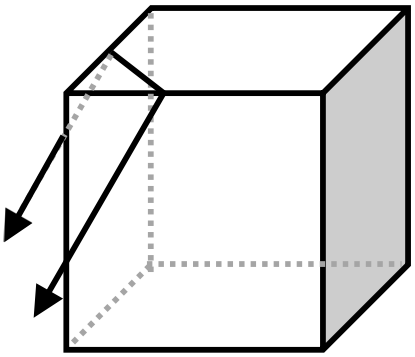

Howard County Public Schools Office of Secondary Mathematics Curricular Projects has licensed this product under a Creative Commons Attribution-NonCommercial-NoDerivs 3.0 Unported License.

Name_____ Date_____

5. 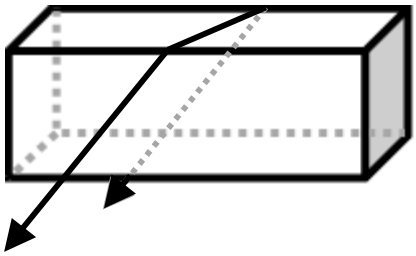	6. 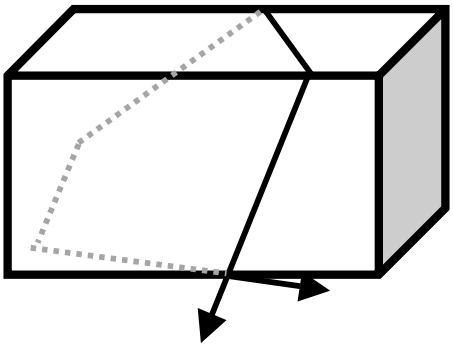
7. 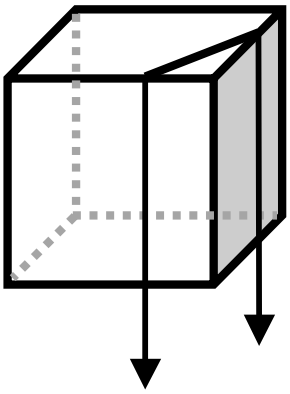	8. 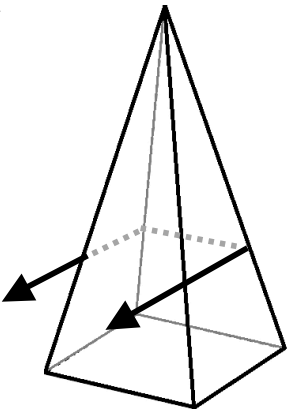

Howard County Public Schools Office of Secondary Mathematics Curricular Projects has licensed this product under a Creative Commons Attribution-NonCommercial-NoDerivs 3.0 Unported License.